Money

BLANK

Count the money in each purse. Write the amount.

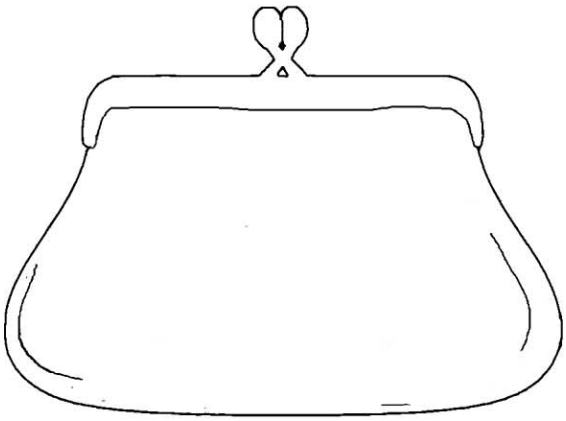

1) total: _____

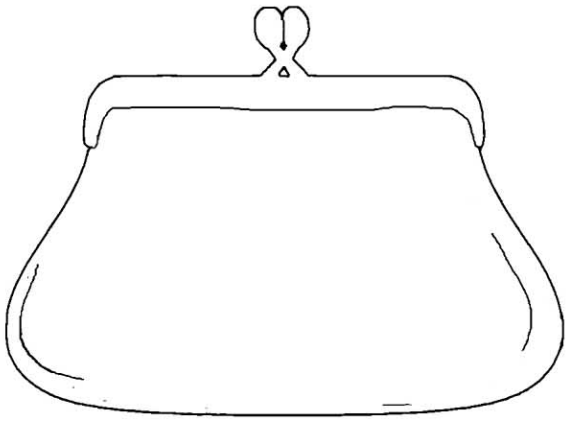

2) total: _____

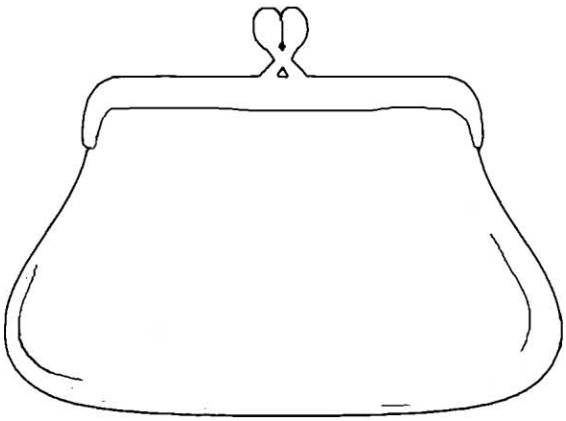

3) total: _____

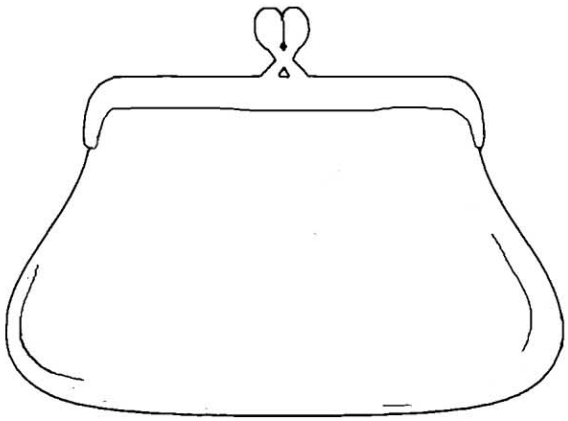

4) total: _____

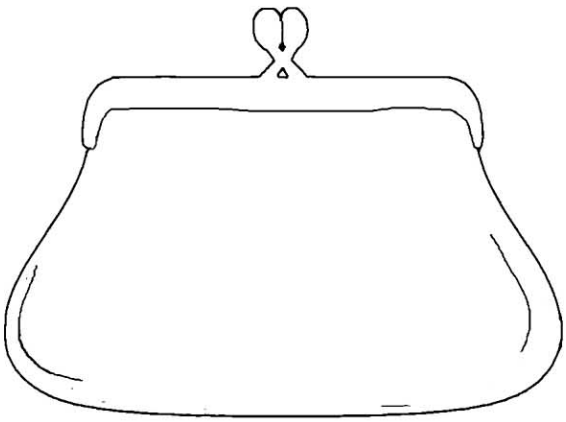

5) total: _____

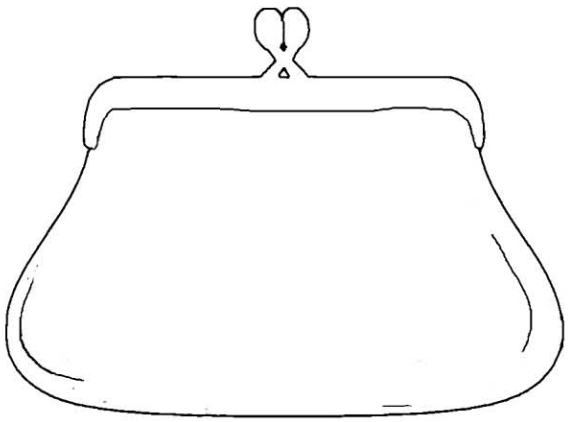

6) total: _____

©www.planet12sun.com